Quiz 5
Chem 3331, Spring 2018
Dr. Richardson

Name:
TA:
Recitation Day & Time:

1.

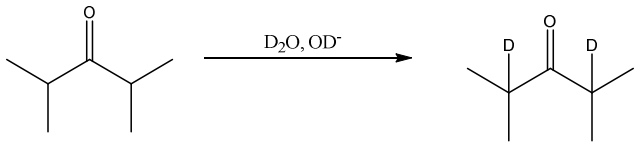

Draw a mechanism for this transformation (6 pts):

2) Complete the following reaction schemes (4pts each).

a)

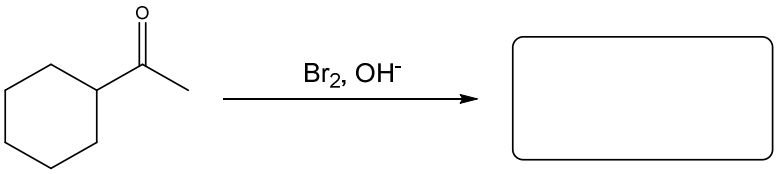

b)

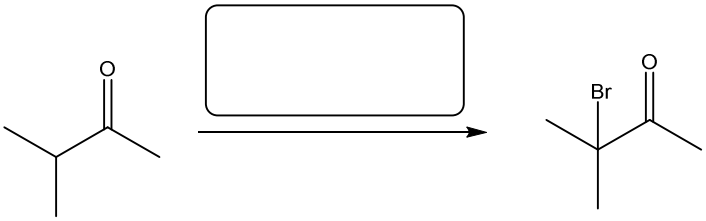

3)

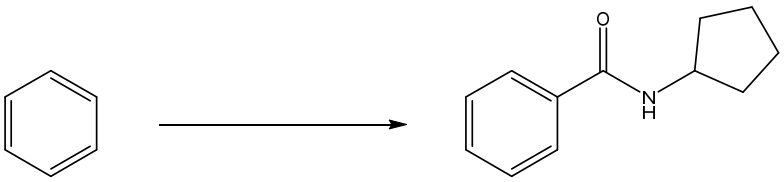

Design a synthesis for the following molecule starting from benzene (6 pts):